DerwenCollege

Learning Resources

Where Learning Comes to Life

E2 - The Germometer

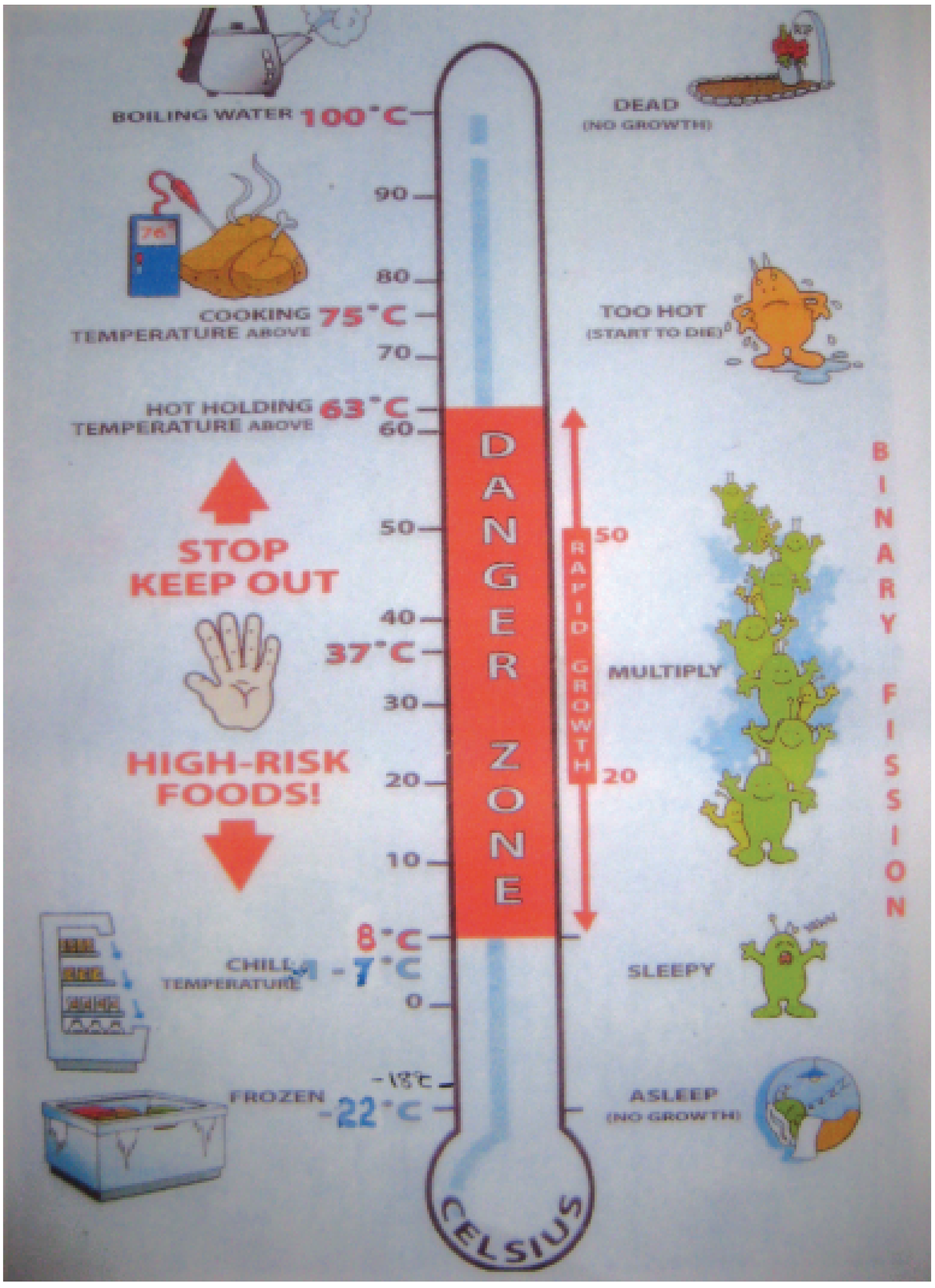

Use the Germometer to answer the following questions.

1) Bacteria grow rapidly at 37°C

True False

2) What temperatures are referred to as the danger zone?

A Between 8°C and 63°C
B Between -18°C and 8°C
C Between 1°C and 7°C

3) What happens to bacteria at -18°C? _____

4) What happens to bacteria at 63ºC? _____

5) What happens to bacteria in a refrigerator?

_____

6) Bacteria die when the temperature reaches 100ºC

True False

7) Why is the temperature range between 5ºC and 63ºC known as the Danger Zone?

_____

_____

8) What is the ideal fridge temperature? _____

9) What is the ideal freezer temperature? _____

10) Name the four conditions that bacteria need to grow and multiply.

1. _____

2. _____

3. _____

4. _____

Tip!

Use the internet to help you if you get stuck!